Biology
Climatograms

Name: _____

Identifying Biomes from Climatograms

Welcome to your climatogram lab. In this lab you will investigate the relationship between the amount of rainfall and the variance of temperature and the effect on the distribution of biomes globally.

Purpose: This exercise provides practice in associating climate (as expressed in monthly averages of precipitation and temperature) with biomes. You will also make predictions about the distribution of a biome via altitude and latitude.

Large ecosystems or biomes can be described in terms of their climate, or long-term weather patterns. The climate of a biome is the result of the interaction of several abiotic factors. These factors include temperature, precipitation, and radiant energy from the sun, evaporation, wind and humidity. These abiotic factors serve to limit the diversity of plants and animals found within an ecosystem. **The two most important of these limiting abiotic factors are temperature and precipitation**.

A climatogram is a graph with a double-Y axis that plots the average monthly temperature & precipitation in a biome. The precipitation is shown with a bar graph and is labeled on the left y-axis. The temperature is shown with a line graph, which is labeled on the right y-axis. The months of the year are the x- axis.

Climatograms of a large ecosystem (or biome) show variation in only two factors- temperature and precipitation. Although there are other factors that affect the climate, a climatogram does give a rough idea of the climate in a particular biome. Below are climatograms for 9 of the 10 biomes of Earth

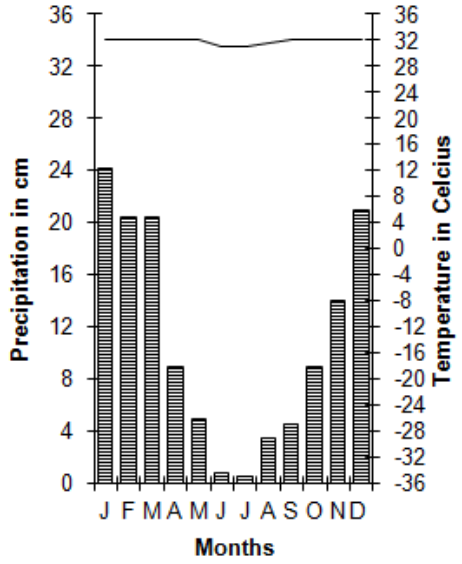

TROPICAL DRY FOREST:
Cuiaba, Brazil

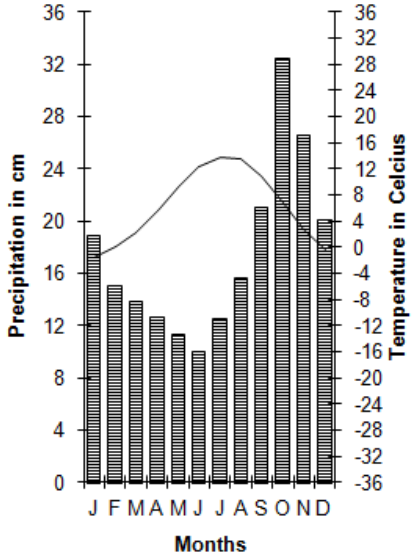

TEMPERATE RAIN FOREST:
Wrangell, Alaska

Biology
Climatograms

Name: _____

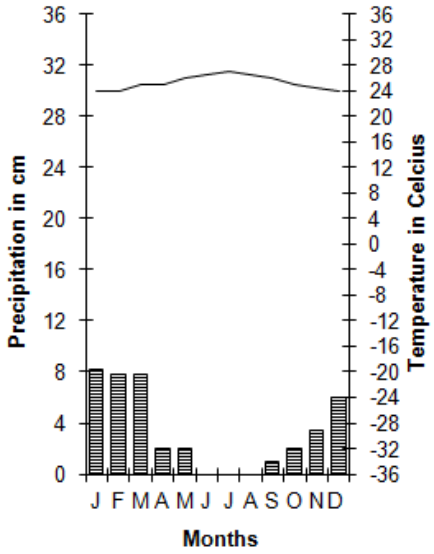

CHAPARRAL:
Santa Monica, California

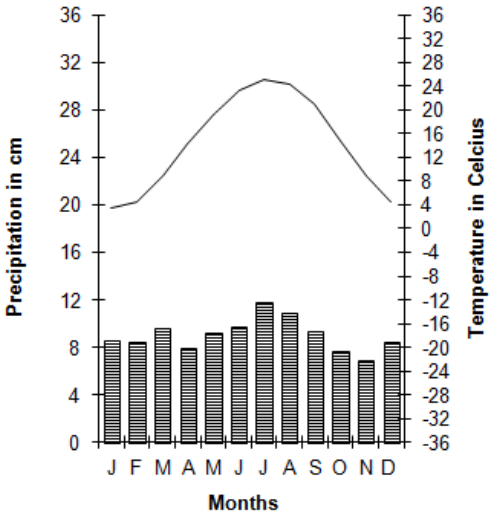

TEMPERATE DECIDUOUS FOREST:
Nashville, Tennessee

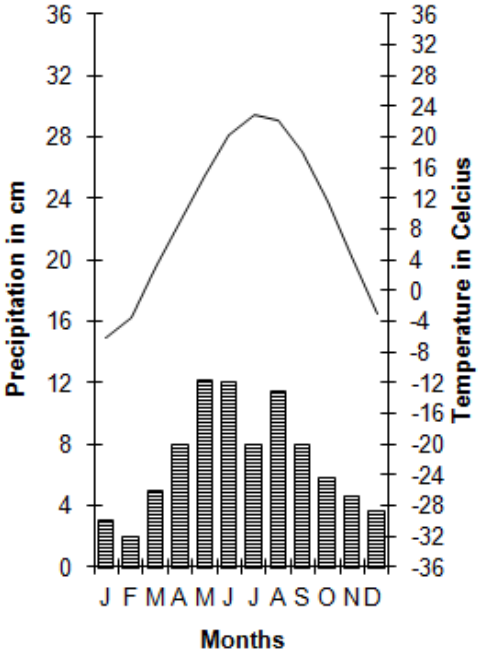

TEMPERATE GRASSLANDS:
Lawrence, Kansas

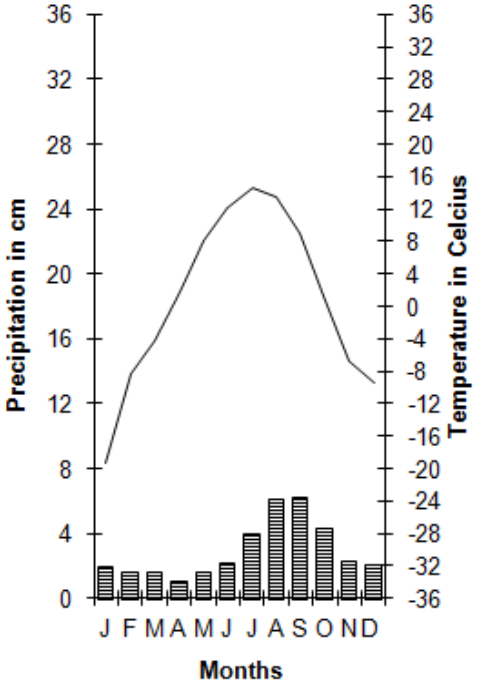

TAIGA:
Anchorage, Alaska

Biology
Climatograms

Name: _____

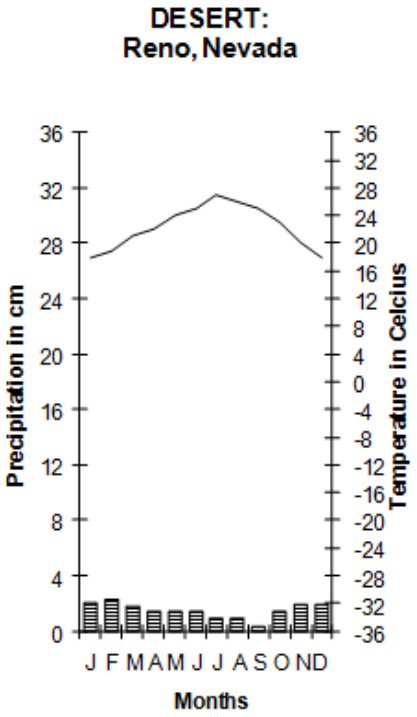

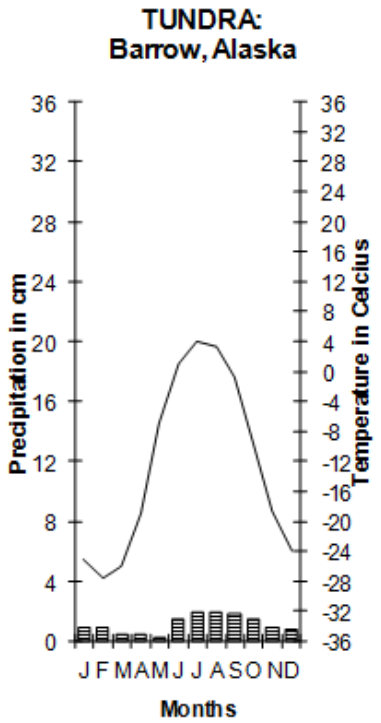

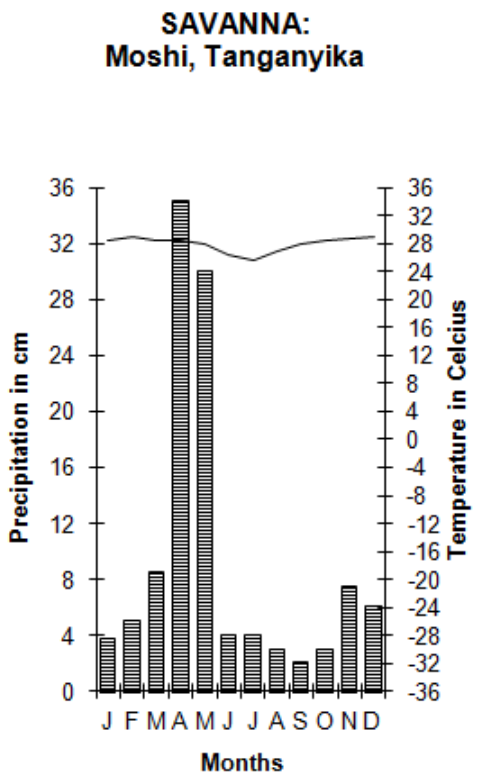

Graph 1: Tropical Rain Forest: Kauai, Hawaii

	J	F	M	A	M	J	J	A	S	O	N	D
P:	50	45	48	94	72	54	59	55	54	51	64	67
T:	20.0	20.1	20.6	21.3	22.1	23.0	23.2	23.6	23.7	23.3	22.2	20.9

Graph 2: Unknown A

	J	F	M	A	M	J	J	A	S	O	N	D
P:	8.1	7.6	8.9	8.4	9.2	9.9	11.2	10.2	7.9	7.9	6.4	7.9
T:	1.1	1.7	6.1	12.2	17.8	22.2	25	23.3	20	13.9	7.8	2.2

Graph 3: Unknown B

	J	F	M	A	M	J	J	A	S	O	N	D
P:	25.8	24.9	31	16.5	25.4	18.8	16.8	11.7	22.1	18.3	21.3	29.2
T:	25.6	25.6	24.4	25	24.4	23.3	23.3	24.4	24.4	25	25.6	25.6

Graph 4: Unknown C

	J	F	M	A	M	J	J	A	S	O	N	D
P:	1	1.3	1	0.3	0	0	0.3	1.3	0.5	0.5	0.8	1
T:	12.8	15	18.3	21.1	25	29.4	32.8	32.2	28.9	22.2	16.1	13.3

Graph 5: Unknown D

	J	F	M	A	M	J	J	A	S	O	N	D
P:	1	1.3	1.8	1.5	1.5	1.3	2.3	2.8	2.8	2.8	2.8	1.3
T:	-22.2	-22.8	-21.1	-14.4	-0.39	1.7	5	5	1.1	-3.9	-10	-17.2

Biology
Climatograms

Name: _____

Procedure:

1.

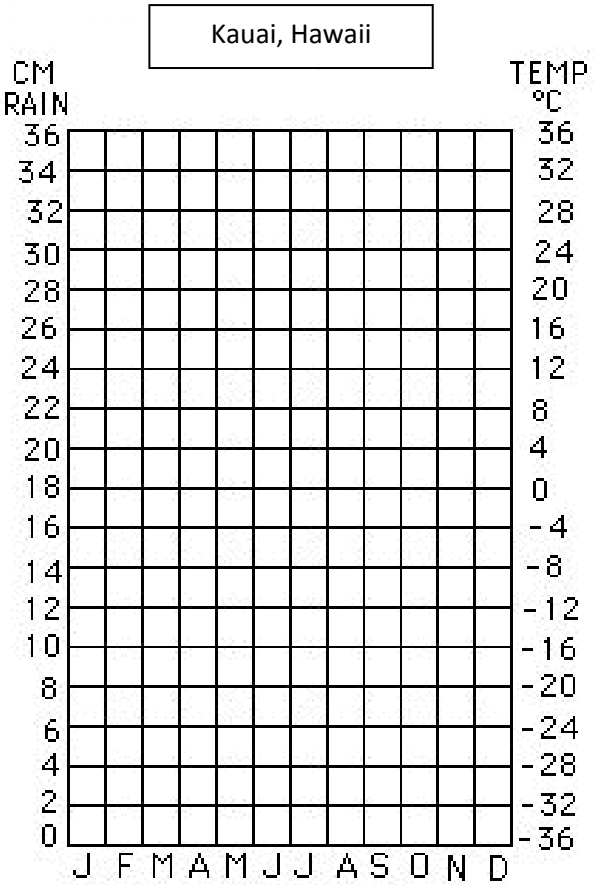

Graph 2

Use the blank templates below.
2. Make a climatogram for the Tropical Rainforest of Hawaii from the data above.
3. Graph the remaining 4 climatograms and use the models given to predict the type of Biome they represent.
4. Be sure that you label each with its biome name.
5. All temperature readings are measured on the right side of the climatogram. All precipitation measurements are on the left side of the climatogram.
6. Be sure to draw line a graph for temperature and a bar graph for precipitation.

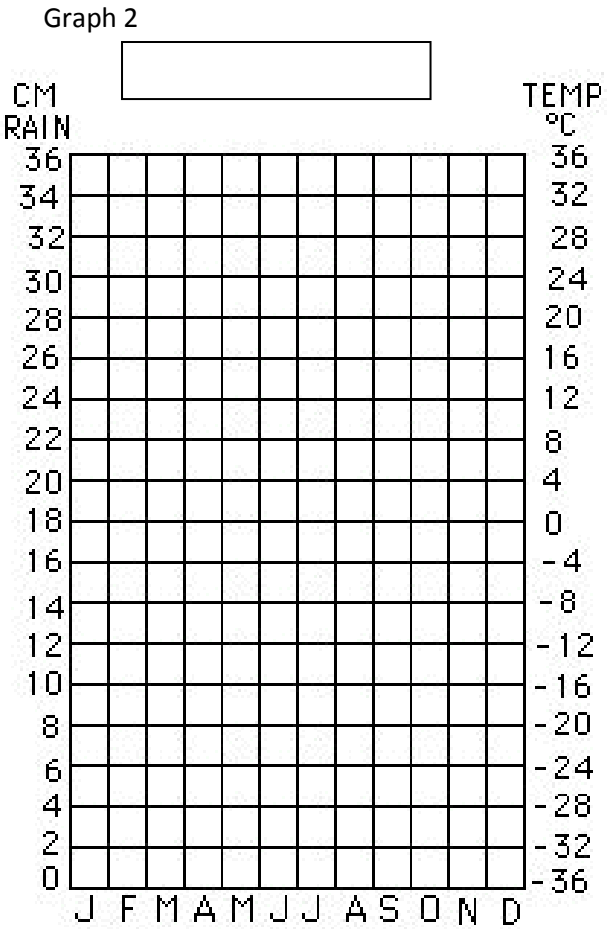

Biology
Climatograms

Name: _____

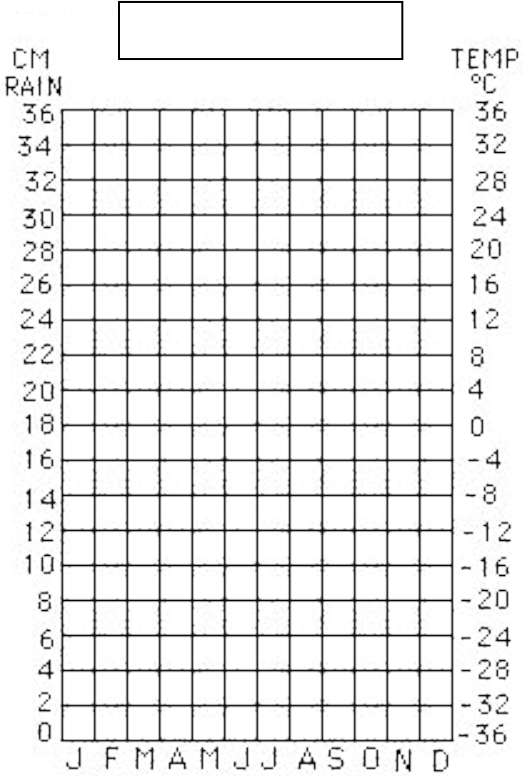

Graph 3

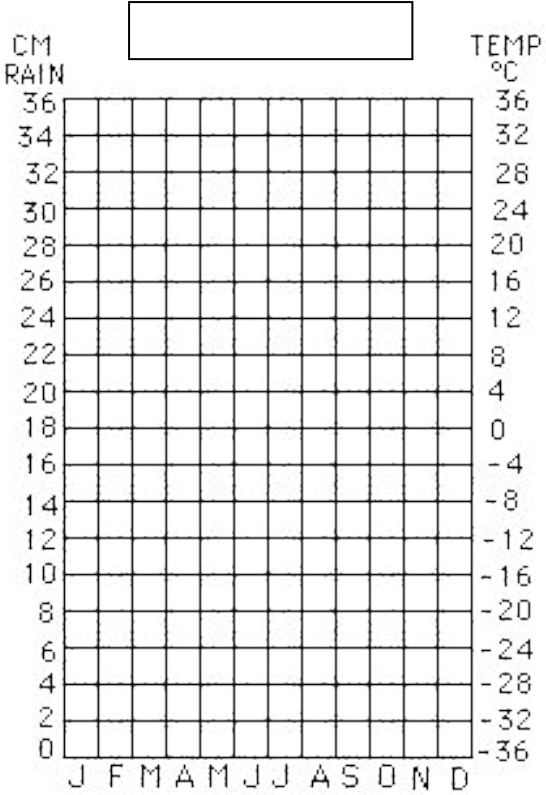

Graph 4

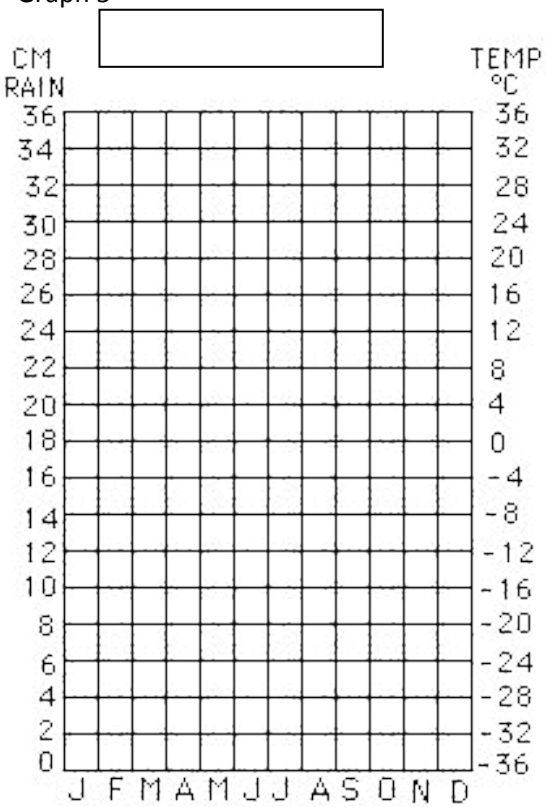

Graph 5

Biology
Climatograms

Name: _____

Analysis Questions

1. Determine the identities of unknown biomes A-D: Explain your reasoning for each.
   Graph 2:

   Graph 3:

   Graph 4:

   Graph 5:

2. Western Washington incldes a Temperate Forest biome. Look up a climatogram for western Washington and compare it with the other climatograms you plotted.

   a. Which climatogram most closely resembles that of a Temperate Forest?

   b. What similarities are there between the two?

   c. What differences are there?

3. How would climatograms be used by scientists? (What is their purpose?)

4. How could altitude (increased and decreased) alter a climatogram?

5. Which biome has the greatest average rainfall? _____

   Least? _____

   Which has the highest average temp? _____

   Lowest? _____