Name _____ Date _____ Class _____

WU: Recognizing Laboratory Safety

I. Observations: **List the locations of ALL safety equipment in the laboratory**

_____

_____

_____

II. Analyze and Conclude: Look at each of the following drawings and explain why the laboratory activities pictured are unsafe.

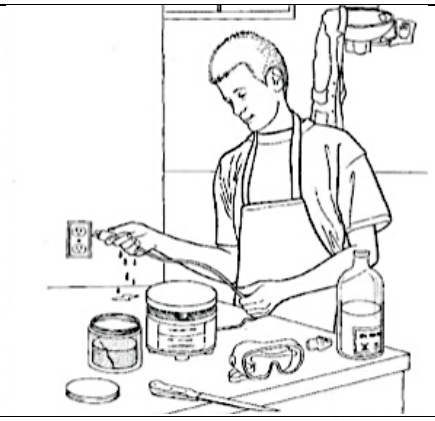	1. _____ _____ _____ _____
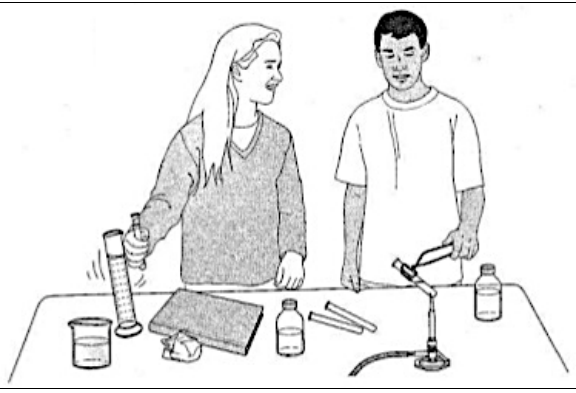	2. _____ _____ _____ _____
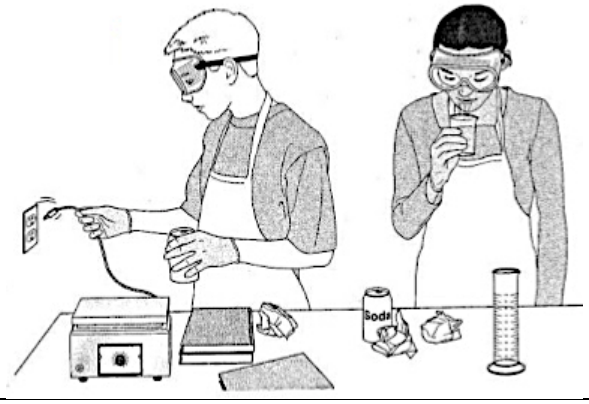	3. _____ _____ _____ _____

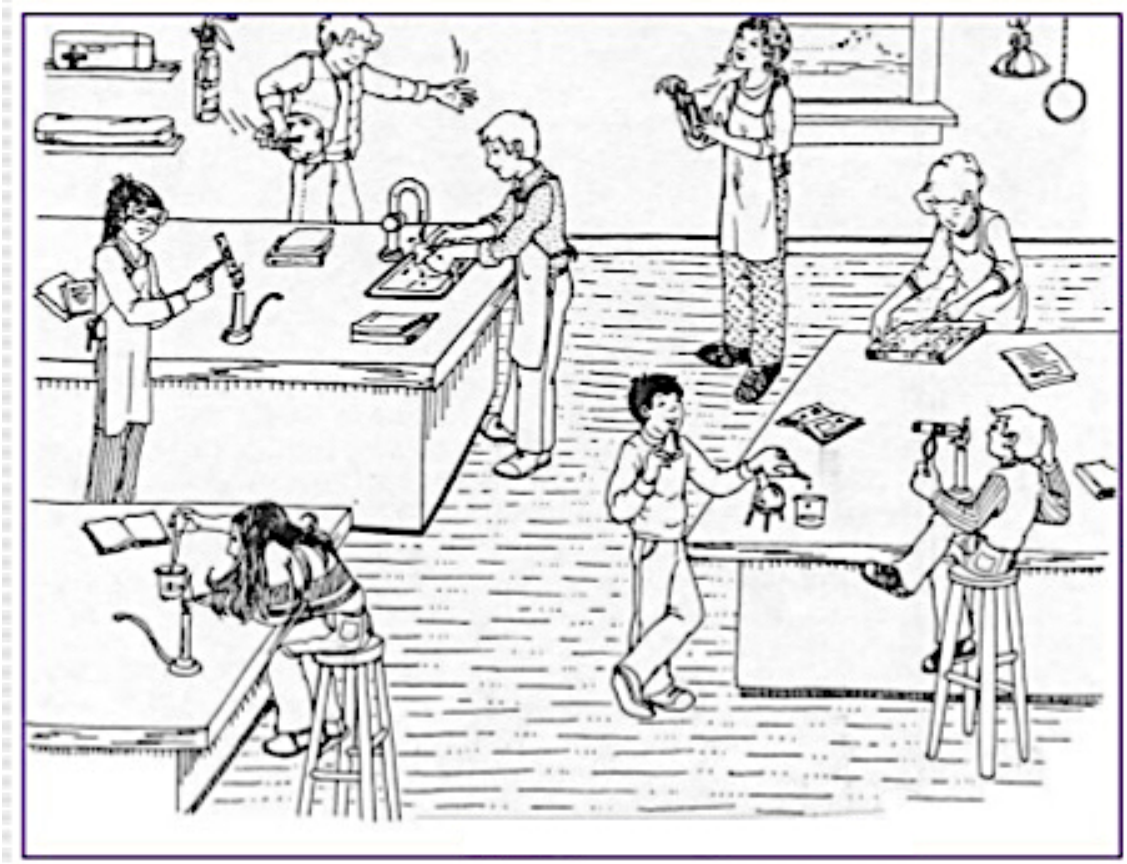

What is wrong? Identify six (6) different safety concerns shown in the picture below.

a) _____

_____

b) _____

_____

c) _____

_____

d) _____

_____

e) _____

_____

f) _____

_____